PASATEMPO

(PARA SABER DO TEMPO)

www.apego.gal

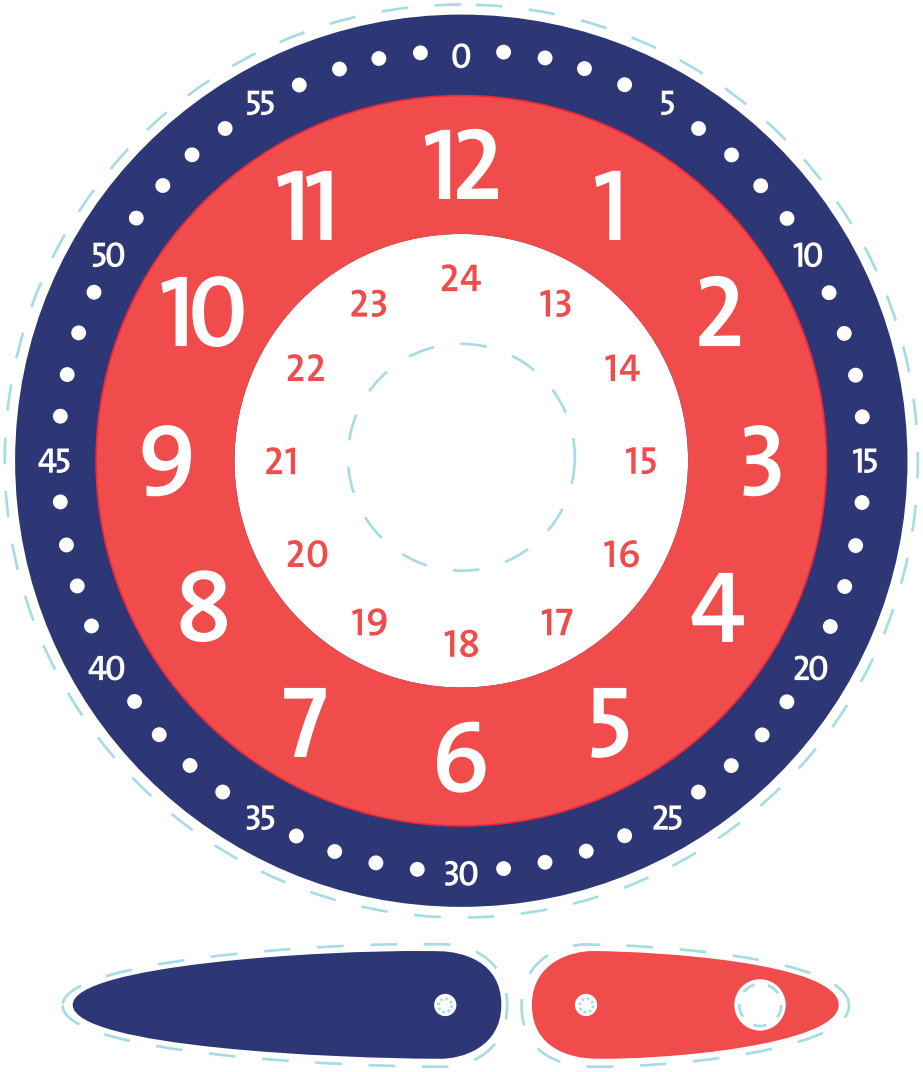

RECORTA E UNE CUNHA TACHOLA DE DOBRE PUNTA

AS TRES EN PUNTO

AS OITO E DEZ

AS CINCO E CUARTO

AS ONCE E VINTE

A UNHA E MEDIA

AS NOVE MENOS VINTE

AS DÚAS MENOS CUARTO

AS CINCO MENOS CINCO

AS DOCE EN PUNTO

QUE HORA É?

PON NO TEU RELOXO A HORA QUE INDICA CADA UN DESTES

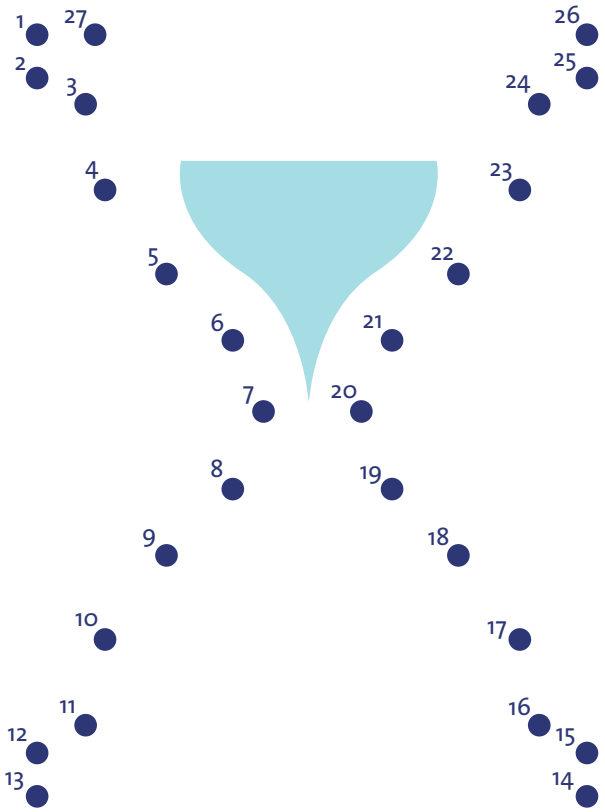

UNE OS PUNTOS E ADIVIÑA QUE É

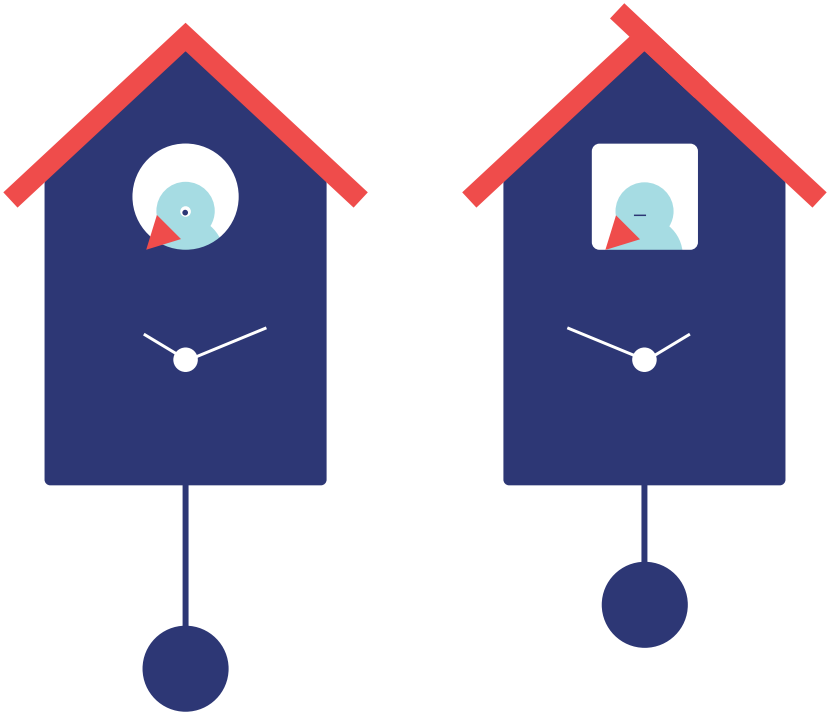

ATOPA AS CINCO DIFERENZAS

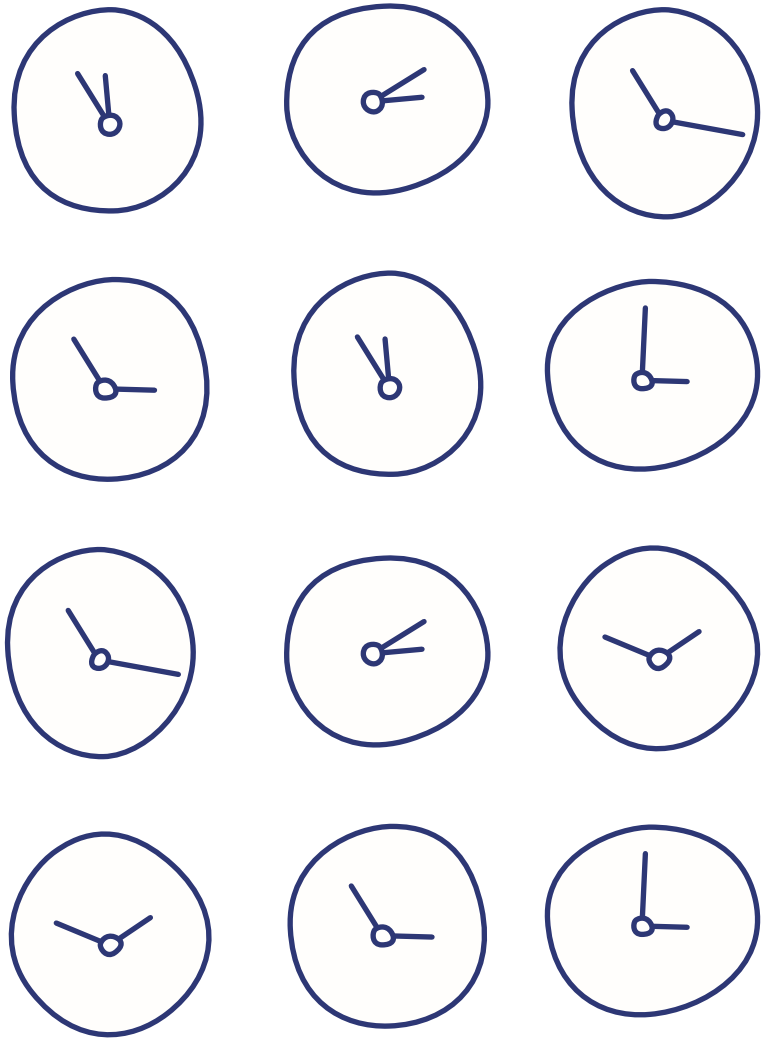

ATOPA AS PARELLAS

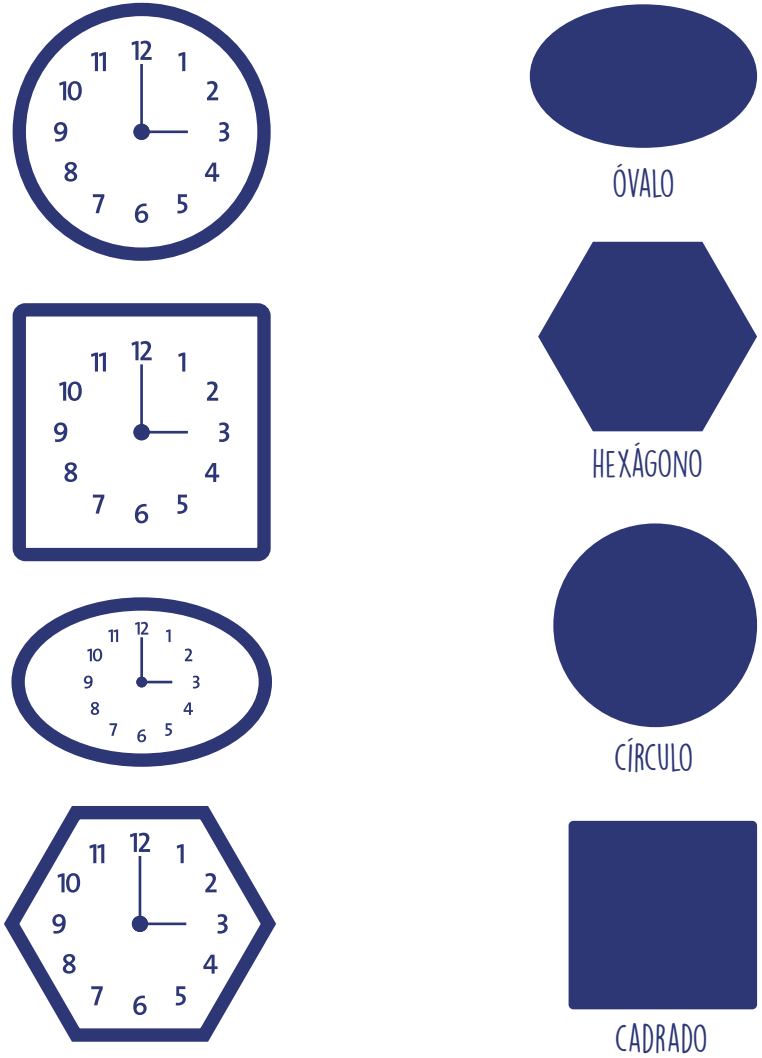

RELACIONA CADA RELOXO COA SÚA FORMA

X V A D H Z O N A P F P H C O
I O C Z M J W X A P R R K F J
P M B S H H A W L R L E R J Z
O L V A D P M X L R G P Y G B
R A H F E O P V U F A A R N S
U Q L Y J K B X G Y I N V F G
J X E X C Q F V A L D A V C M
F Y E W X A M H B P H M E Q K
Z I O I Z E R T N I R E R K G
B E L B I F S E M X Y S A M M
A M L S H D I Q L M S W N K C
R H O U T O N O T O Z L Z V L
O V Y X I Q W K O A H Z G H T
H I L F V E N R W J X N D W K
C M X S Y R E L O X O K D V S

RELOXO	HORA	SEMANA	ANO	OUTONO
AGULLA	DÍA	MES	VERÁN	INTRE

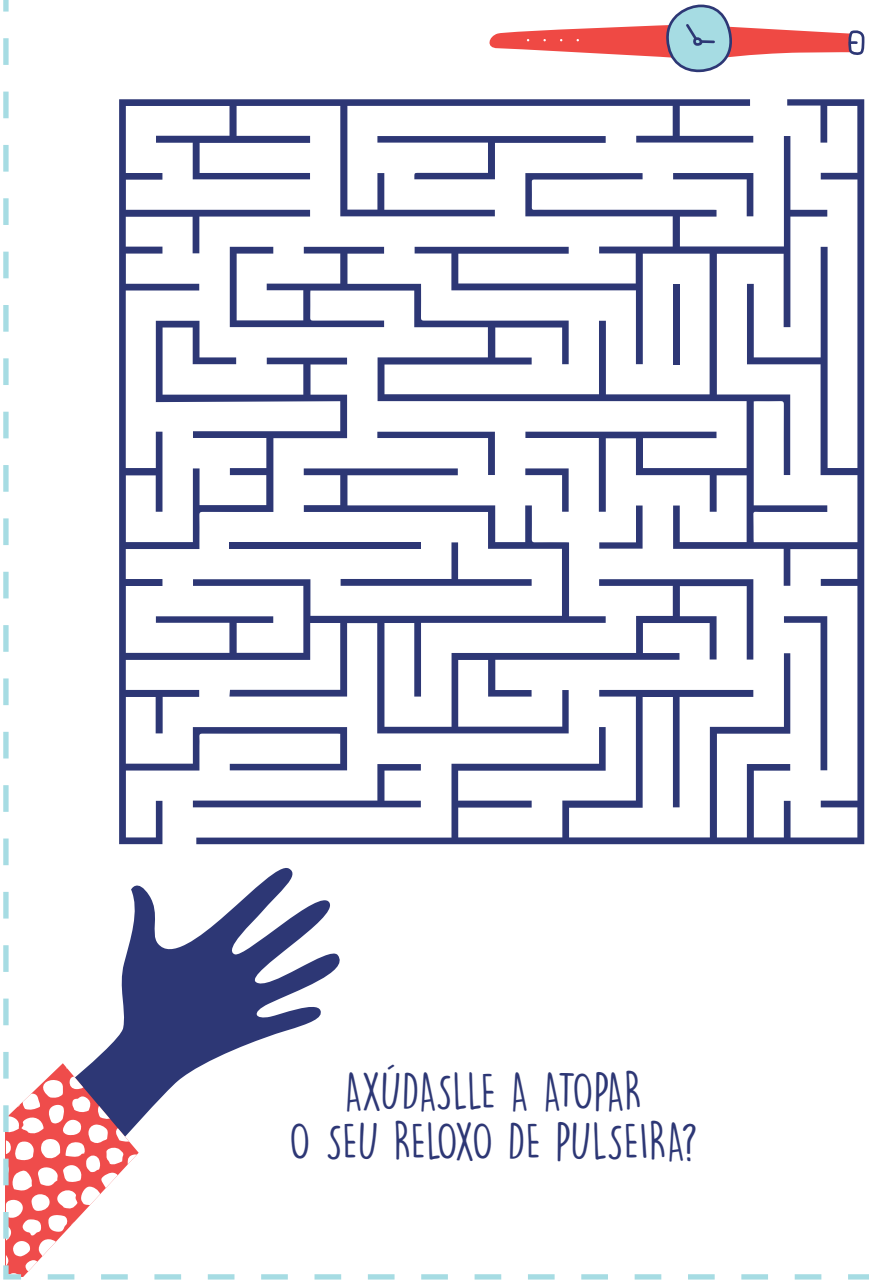

AXÚDASLLE A ATOPAR
O SEU RELOXO DE PULSEIRA?